Name: _____

Activity 0.2 ◆ Making Squares

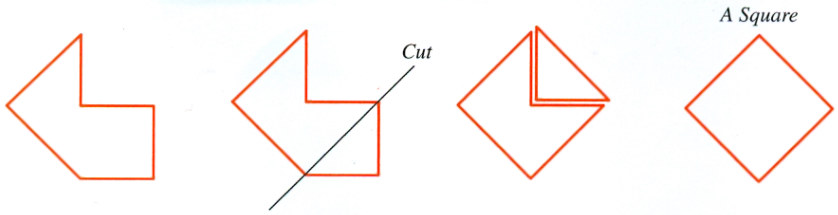

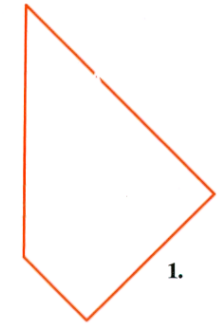

In each of the figures that follow, make one straight cut. If you do it right, the two pieces will form a square.

1.

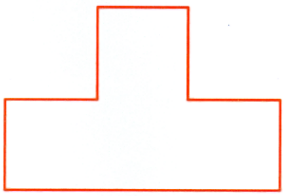
2.

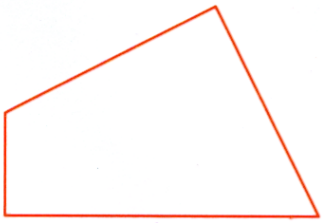
3.

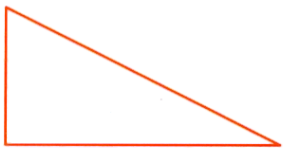
4.

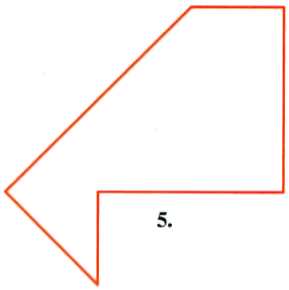
5.

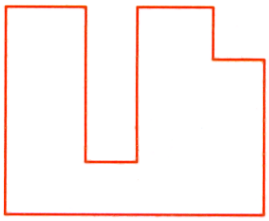
6.

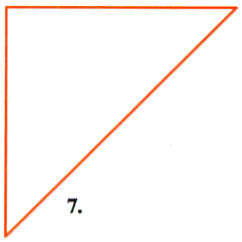
7.

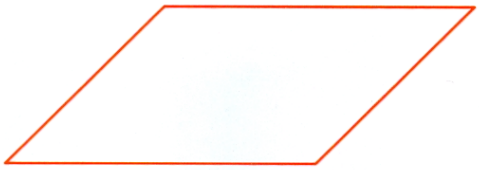
8.

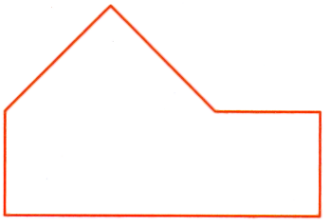
9.

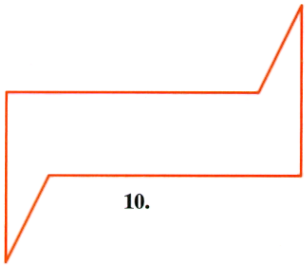
10.

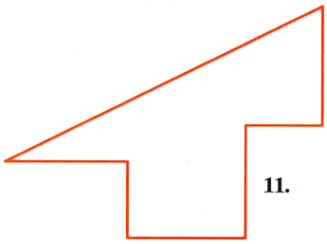
11.

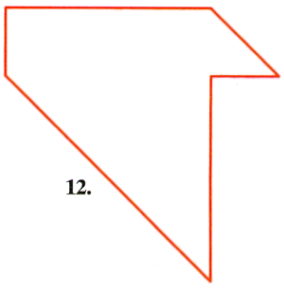
12.

At least one of the figures shown can be cut in different ways that work. Can you figure out which one(s)?